Name: _____ Date: _____

Area

Find the area of each of the shapes below.

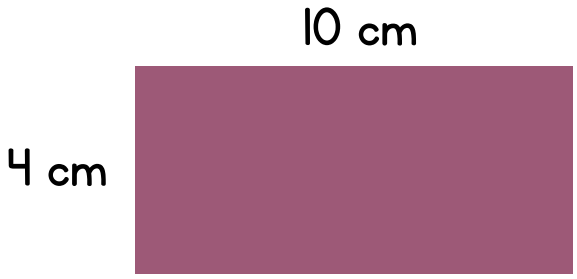

Area _____

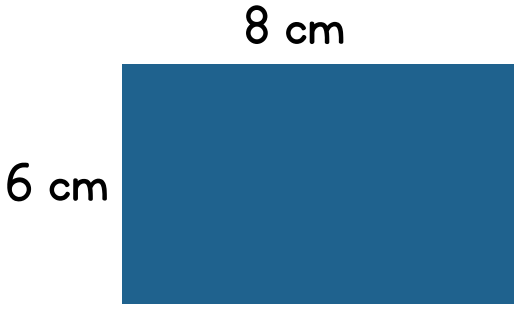

Area _____

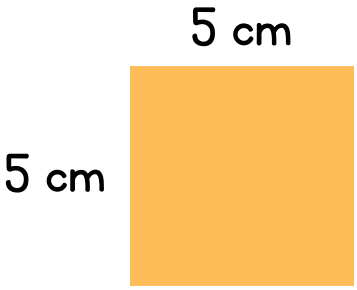

Area _____

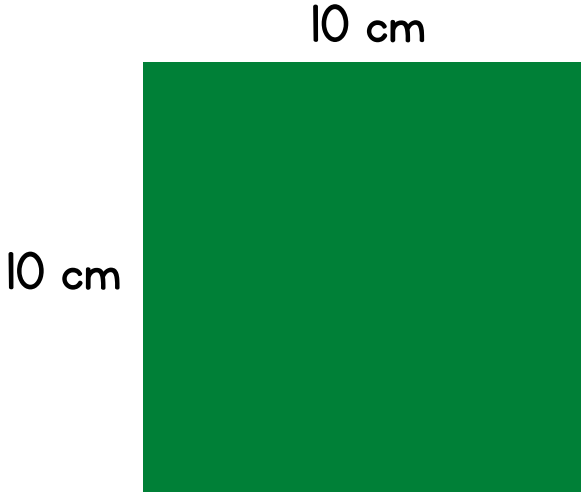

Area _____

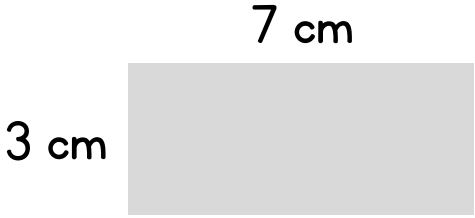

Area _____

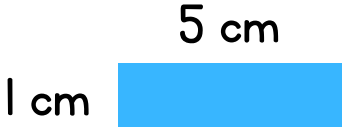

Area _____

Answer key

Area

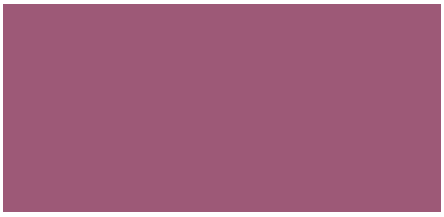

Find the area of each of the shapes below.

10 cm

4 cm

Area 40 cm^2

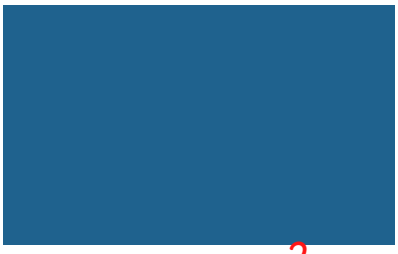

8 cm

6 cm

Area 48 cm^2

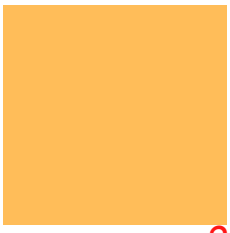

5 cm

5 cm

Area 25 cm^2

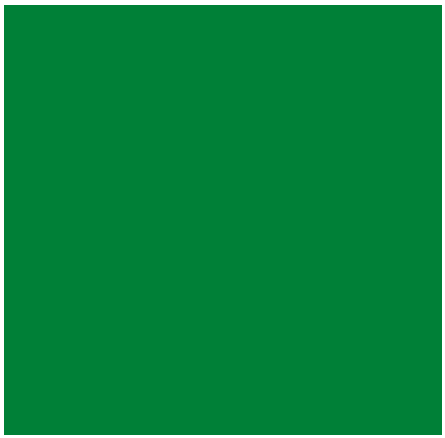

10 cm

10 cm

Area 100 cm^2

7 cm

3 cm

Area 21 cm^2

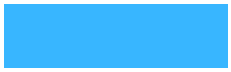

5 cm

1 cm

Area 5 cm^2