Name: Date:

WRITING INEQUALITIES

Construct the inequality according to the balance.

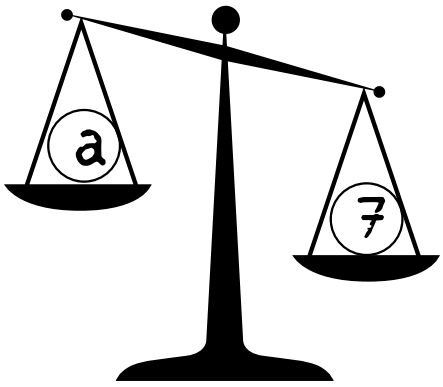

$a < 7$

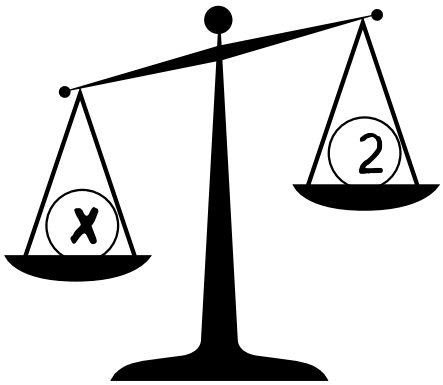

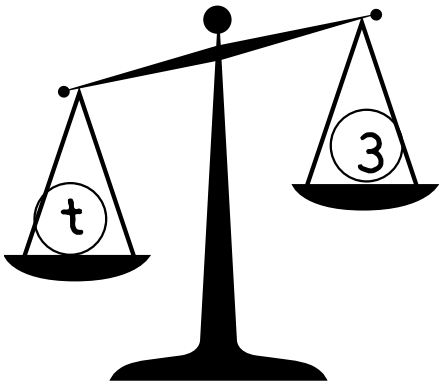

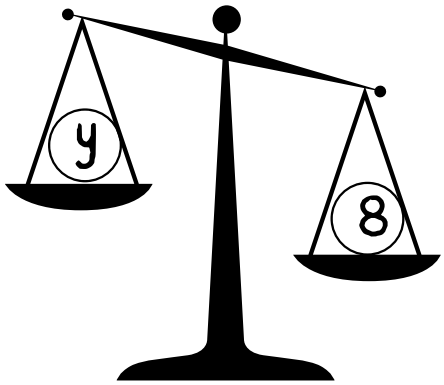

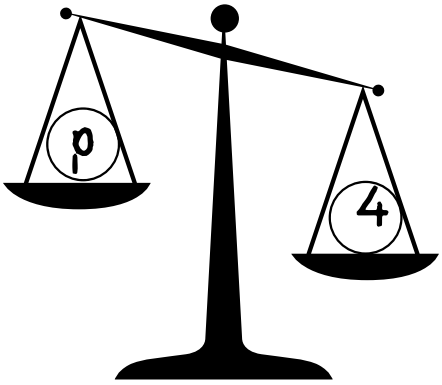

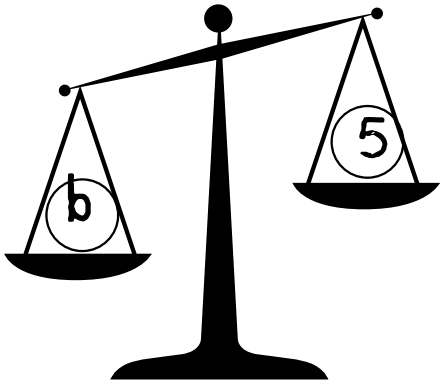

Answer key

WRITING INEQUALITIES

Construct the inequality according to the balance.

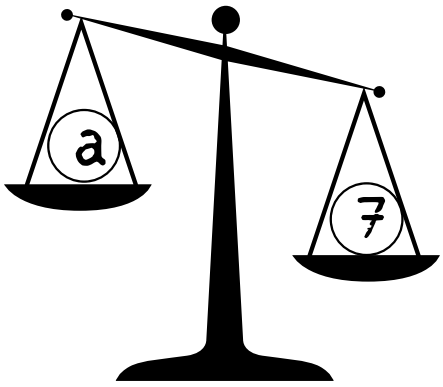

$a < 7$

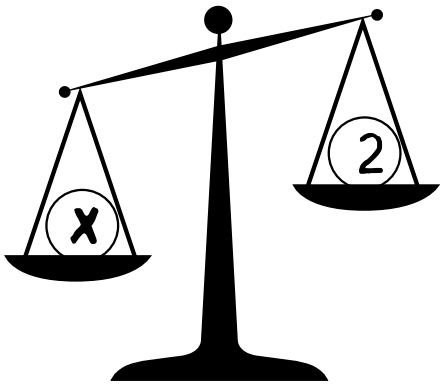

$x > 2$

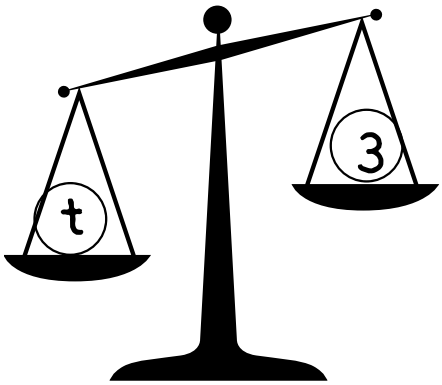

$t > 3$

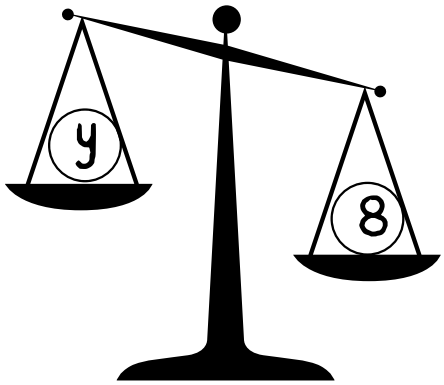

$y < 8$

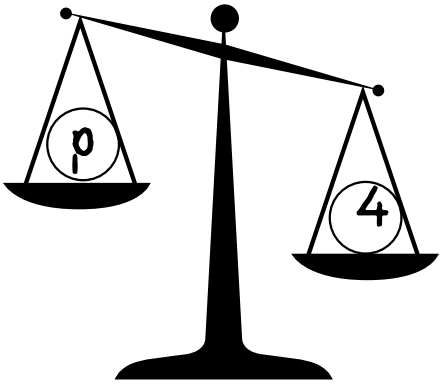

$p < 4$

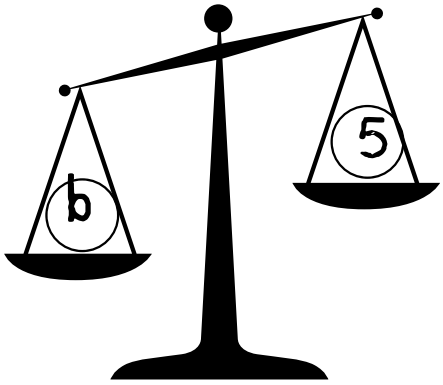

$b > 5$